Prénom : ..... Date : .....

COMPTER	Je compte jusqu'à… 10 (08)

- **Complète la suite numérique de 0 à 10 :**

0	1	2	3	4	5	6	7	8	9	10

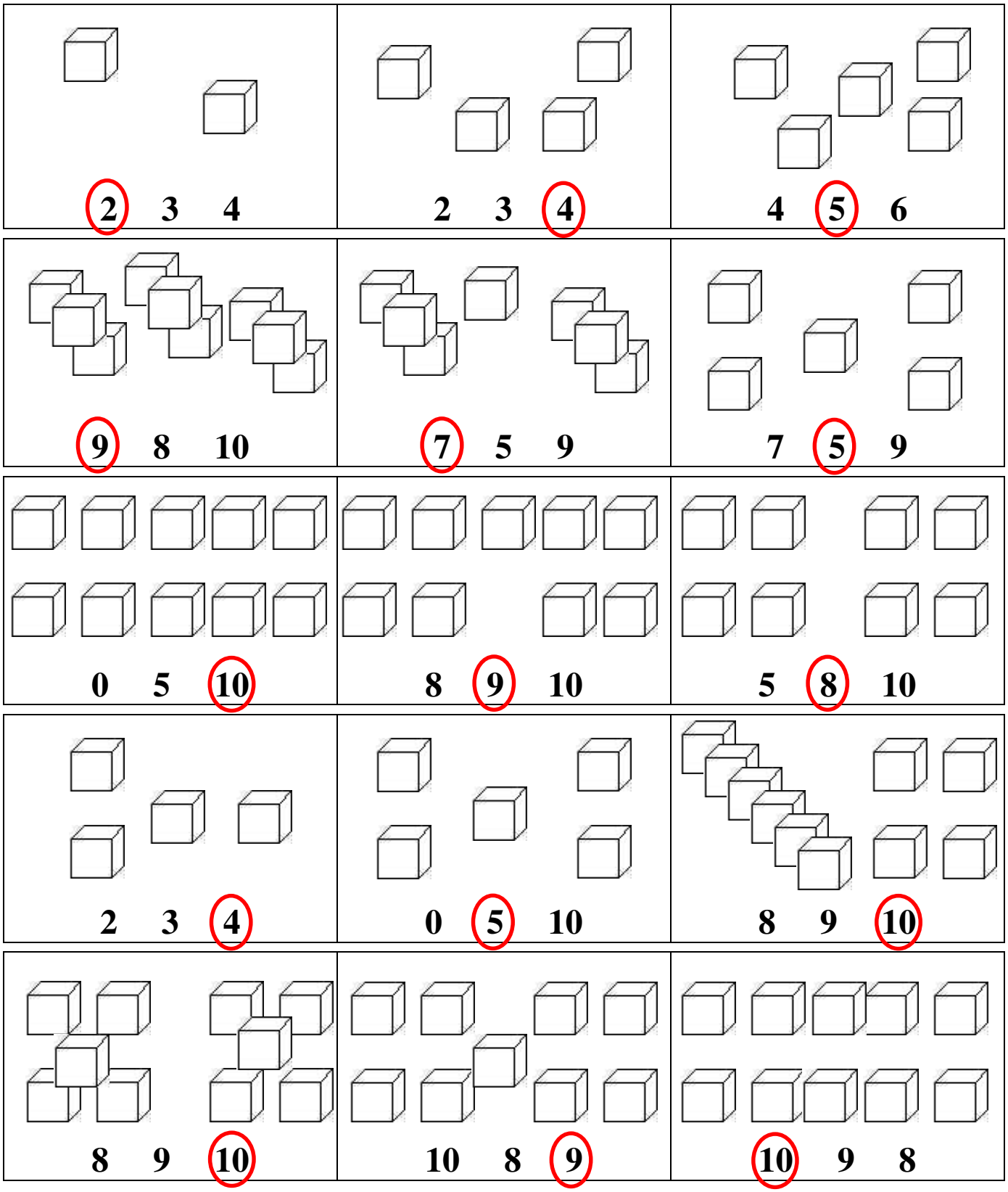

- **Combien y a-t-il de cubes dans les cases suivantes ?**