Prénom : ..... Date : .....

6 + 5 (06)	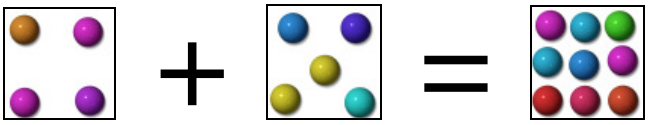 4 + 5 = 9

- Complète et calcule :

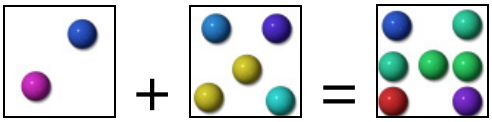 2 + 5 = 7	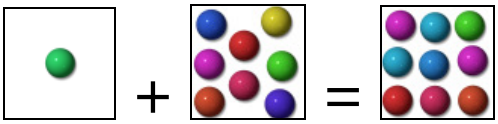 1 + 8 = 9
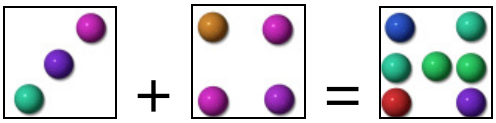 3 + 4 = 7	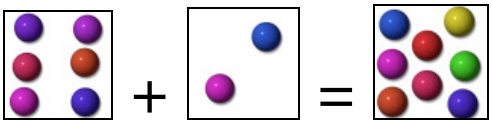 6 + 2 = 8
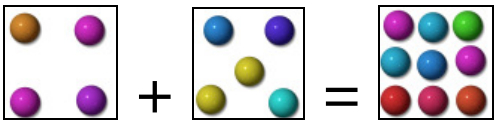 4 + 5 = 9	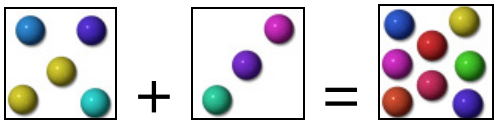 5 + 3 = 8
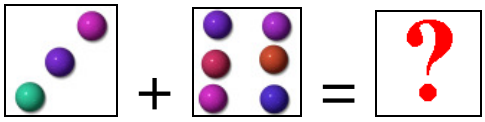 3 + 6 = 9	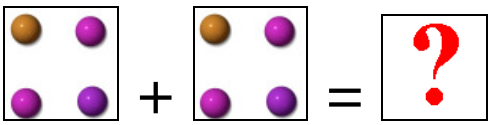 4 + 4 = 8
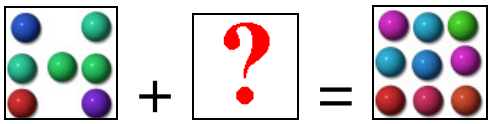 7 + 2 = 9	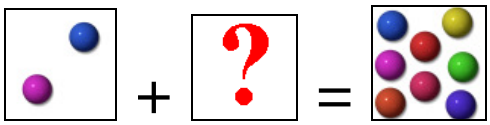 2 + 6 = 8
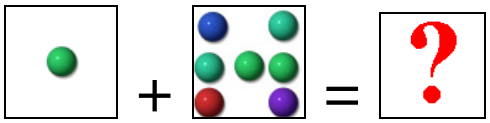 1 + 8 = 9	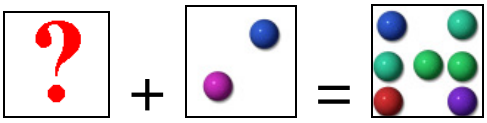 5 + 2 = 7