Prénom : …… Date : ……

MESURE	**LES AIRES** (06) Exercices

1.

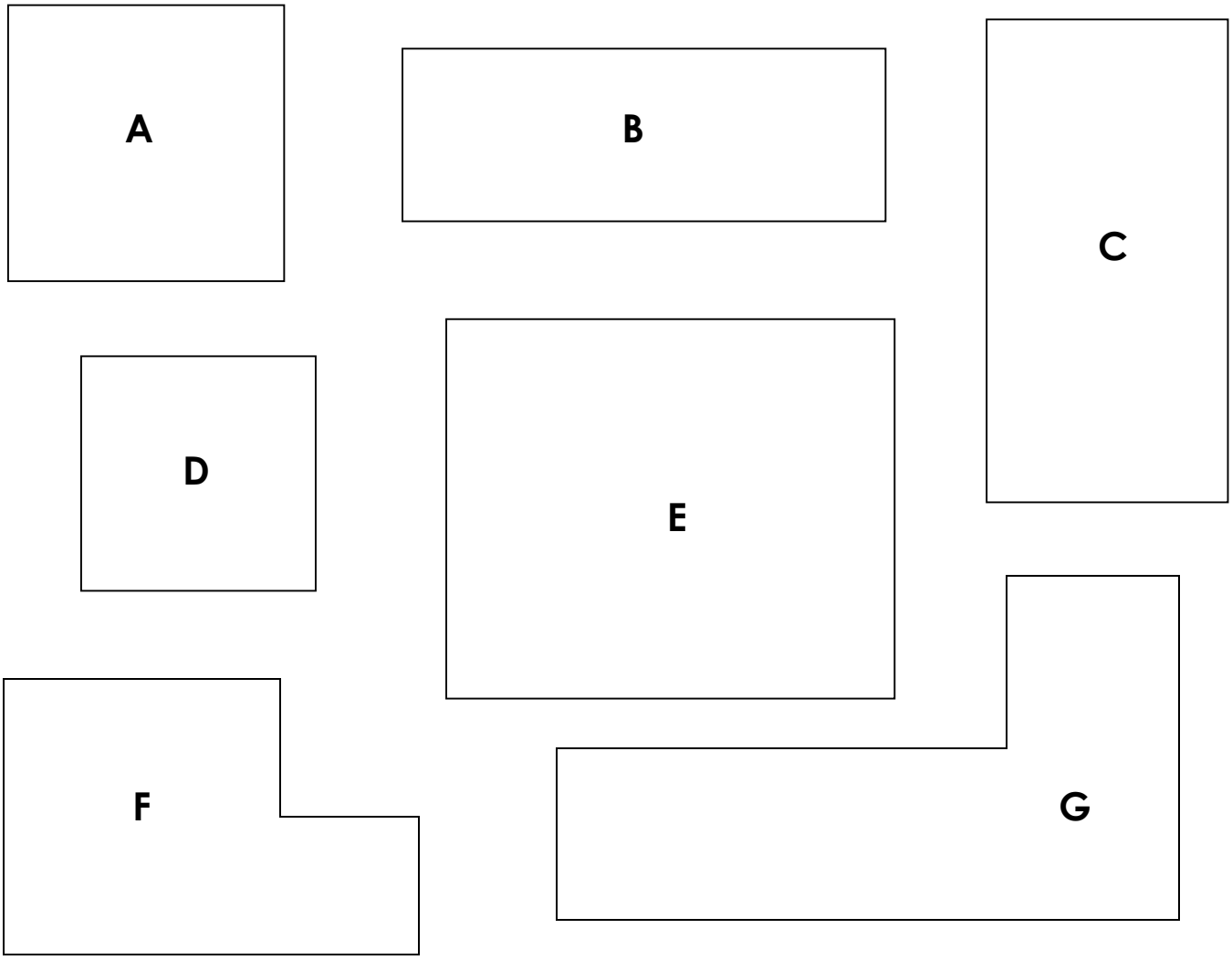

/ Ecris les mesures de chaque côté des figures suivantes :

2./ Calcule le périmètre (en cm) et l'aire (en cm²) de ces figures :

	Périmètres	**Aires**
A	……	……
B	……	……
C	……	……
D	……	……
E	……	……
F	……	……
G	……	……