Prénom : ..... Date : .....

COMPTER	Je compte jusqu'à… 10 (07)

- **Complète la suite numérique de 0 à 10 :**

0	1	…	…	…	…	…	…	…	…	……

- **Combien y a-t-il de cercles dans les cases suivantes ? (Entoure la bonne réponse)**

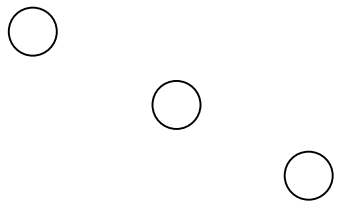 **2 3 4**	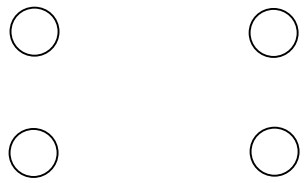 **2 3 4**	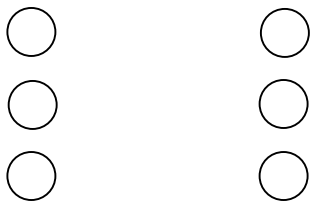 **4 5 6**
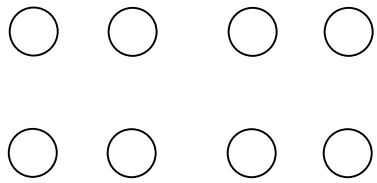 **9 8 10**	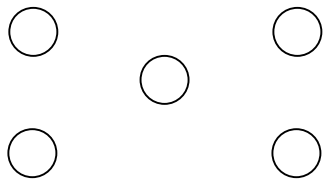 **7 5 9**	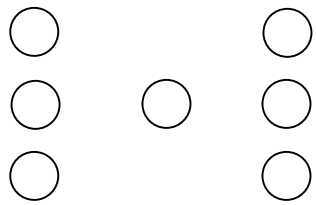 **7 5 9**
0 1 10	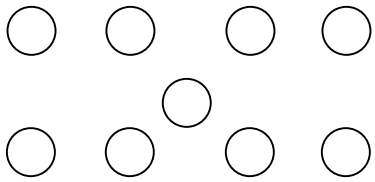 **8 9 10**	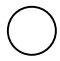 **1 2 3**
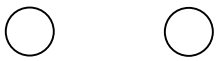 **2 3 4**	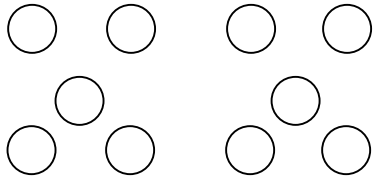 **0 5 10**	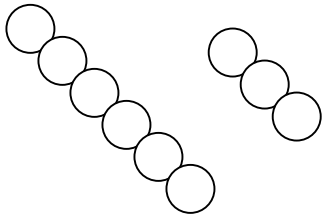 **8 9 10**
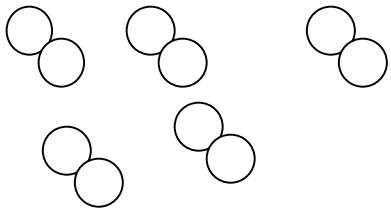 **8 9 10**	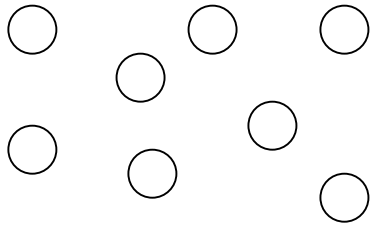 **10 8 9**	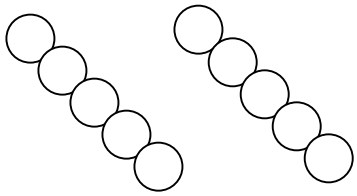 **10 9 8**