Prénom : ..... Date : .....

COMPTER	Je compte jusqu'à… 7 (02)

1	2	3	4	5	6	7

- **Combien y a-t-il de formes ?**

2	4	3	0
1	5	2	6
7	0	4	3
3	5	7	1

- **Entoure le plus GRAND des trois nombres :**

7 – 5 – 3 | 5 – 4 – 6 | 6 – 5 – 7

2 – 3 – 1 | 5 – 0 – 6 | 3 – 6 – 4

- **Entoure le plus PETIT des trois nombres :**

7 – 5 – 3 | 5 – 4 – 6 | 0 – 5 – 3