Prénom : ..... Date : .....

7 - 4 (05)	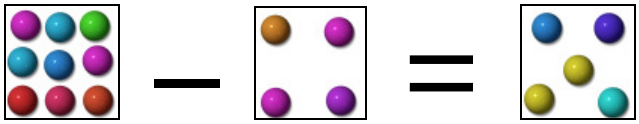 **9 – 4 = 5**

- Complète et calcule :

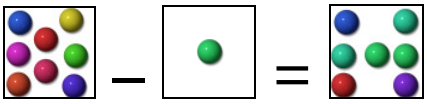 ..... – ..... = ...	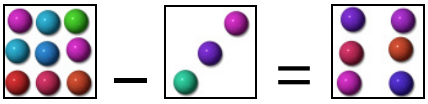 ..... – ..... = ...
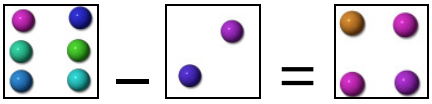 ..... – ..... = ...	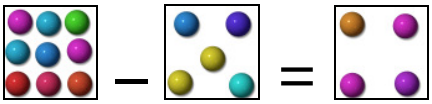 ..... – ..... = ...
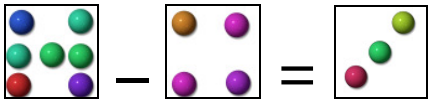 ..... – ..... = ...	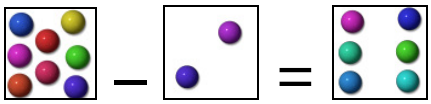 ..... – ..... = ...
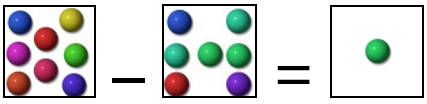 ..... – ..... = ...	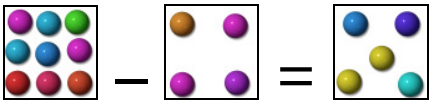 ..... – ..... = ...
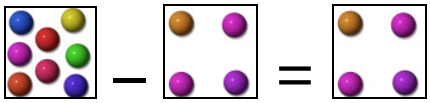 ..... – ..... = ...	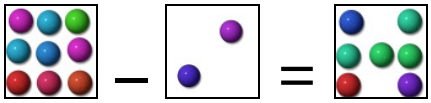 ..... – ..... = ...
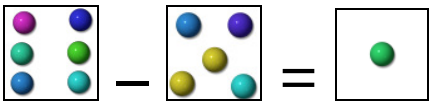 ..... – ..... = ...	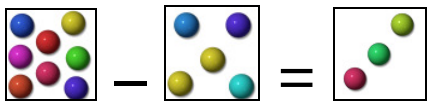 ..... – ..... = ...
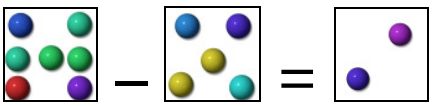 ..... – ..... = ...	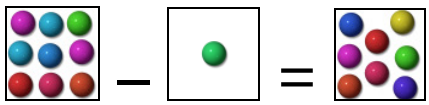 ..... – ..... = ...