Prénom : ..... Date : .....

7 - 4 (05)	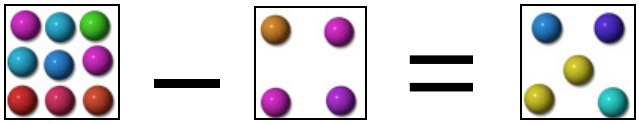 **9 – 4 = 5**

- Complète et calcule :

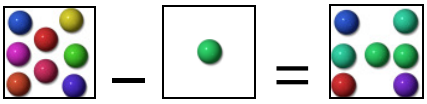 8 – 1 = 7	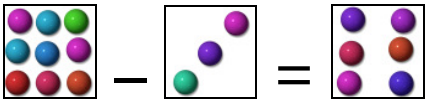 9 – 3 = 6
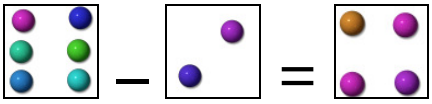 6 – 2 = 4	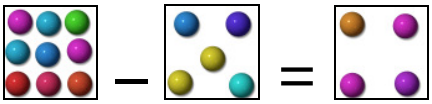 9 – 5 = 4
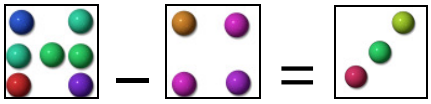 7 – 4 = 3	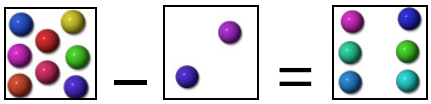 8 – 2 = 6
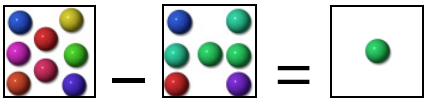 8 – 7 = 1	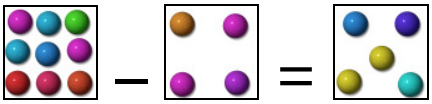 9 – 4 = 5
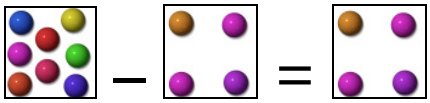 8 – 4 = 4	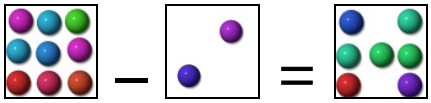 9 – 2 = 7
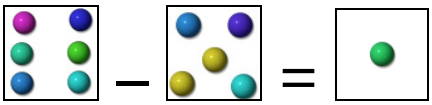 6 – 5 = 1	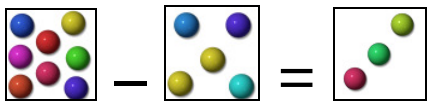 8 – 5 = 3
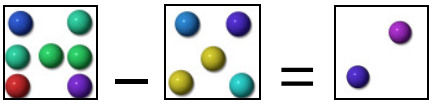 7 – 5 = 2	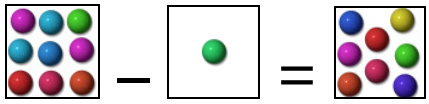 9 – 1 = 8